
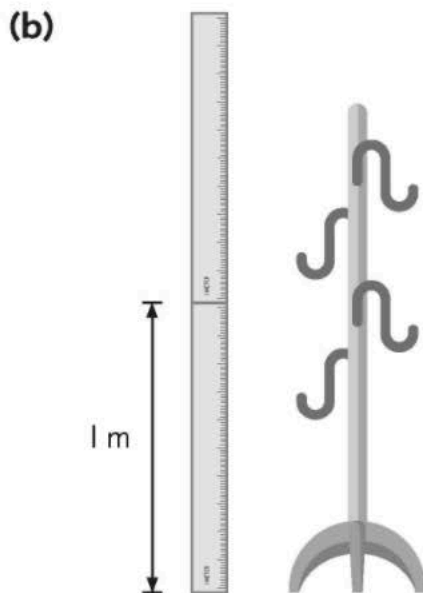


Exercise 5A Measure and Estimate Length in Metric Units (I)

I. Fill in the blanks with **more** or **less**.



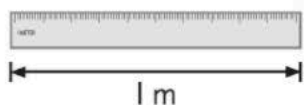

The length of the curtain rod is _____ than 3 meters.



The height of the coat stand is _____ than 2 meters.

2. Fill in the blanks.

(a)

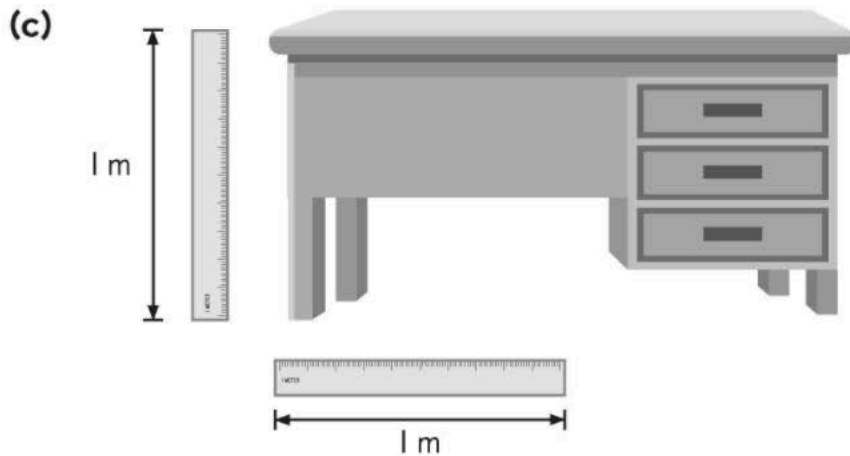


The bulletin board is about _____ meters long.

(b)

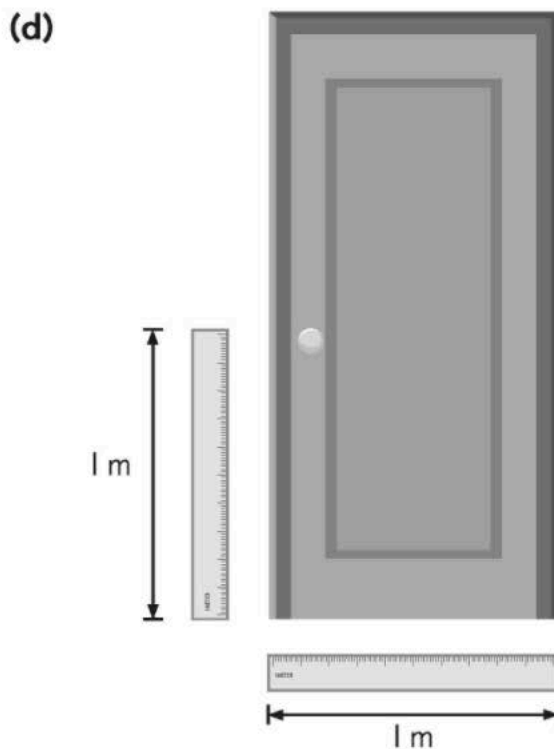


The van is about _____ meters tall.



The desk is about _____ meter tall.

The desk is about _____ meters long.

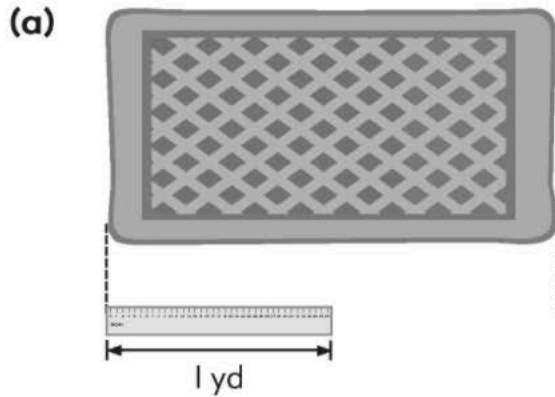


The width of the door is about _____ meter.

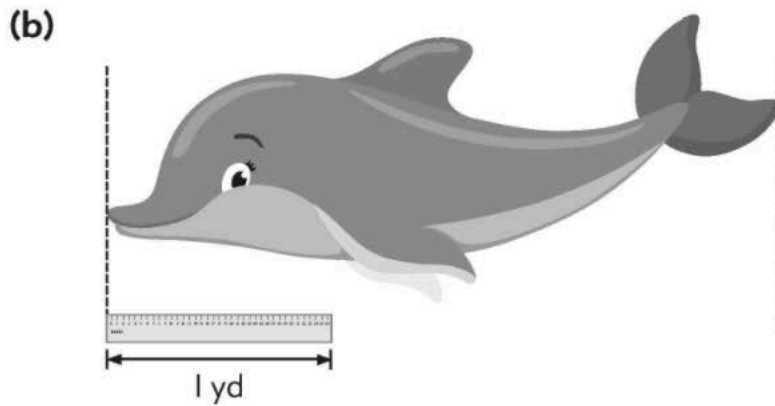
The height of the door is about _____ meters.

Exercise 5B Measure and Estimate Length in Customary Units (3)

I. Fill in the blanks.




The length of the blanket is about _____ yards.



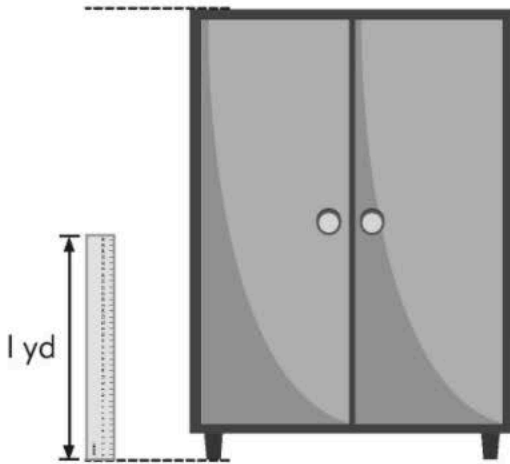
The baby dolphin is about _____ yards long.

(c)



The lamppost is about _____ yards tall.

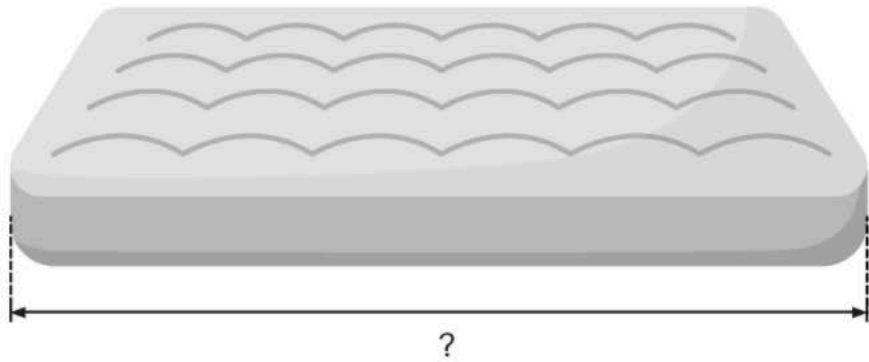
(d)



The height of the cupboard is about _____ yards.


2. Write **feet** or **yards**.

(a)



The length of the mattress is about 6 _____.

(b)



The length of the truck is about 4 _____.