Name: _____ Date: _____

Practice On Your Own

1.

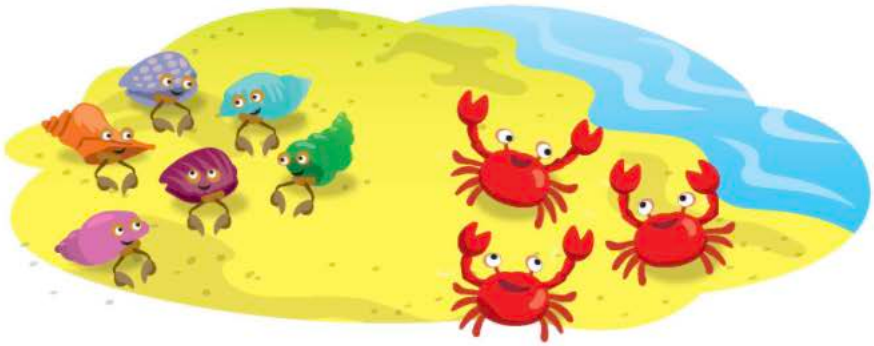

Look at the picture.
Write the number.

6 and _____ make 9.

---

2. Count the 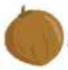 .

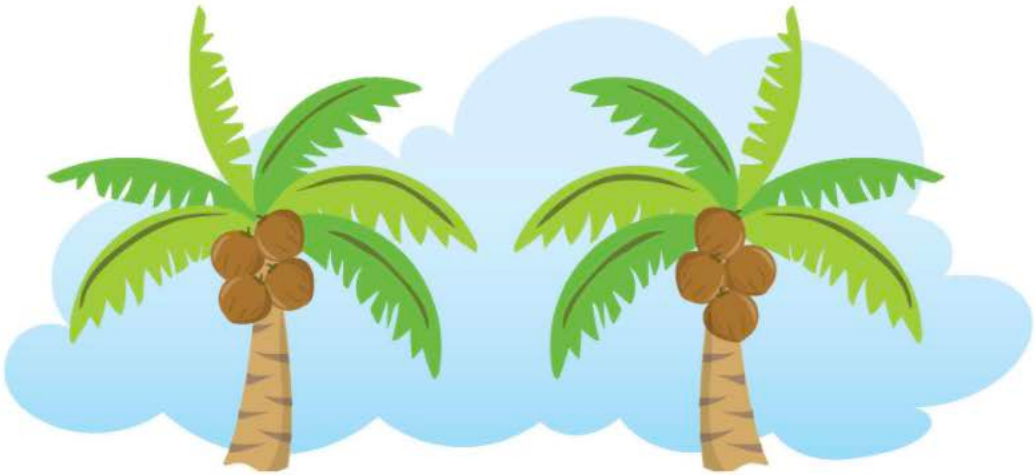

Write the numbers.

_____ and _____ make _____.

_____ is _____ and _____.

© 2022 Marshall Cavendish Education Pte Ltd

Think!

3.

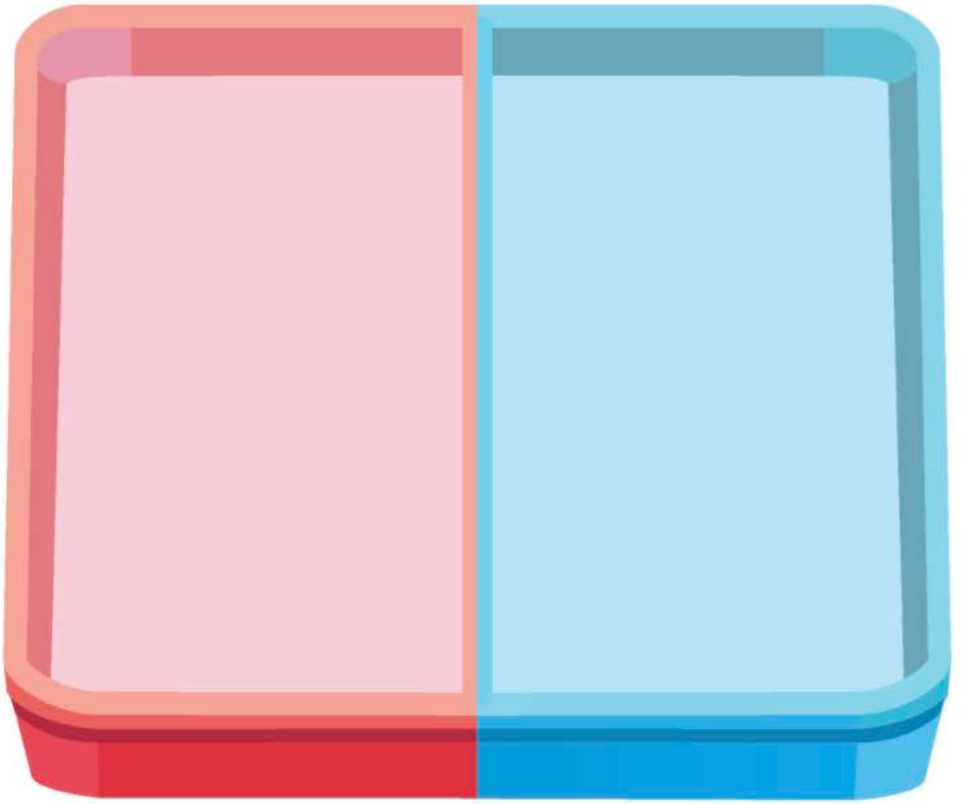

(a) Elizabeth has 9 .
She keeps them in a .
Draw to show the parts that make 9.

(b) What other numbers make 9?
Write the numbers.

_____ and _____ make 9.

_____ and _____ make 9.

_____ and _____ make 9.

© 2022 Marshall Cavendish Education Pte Ltd

Name: _____ Date: _____

Learn

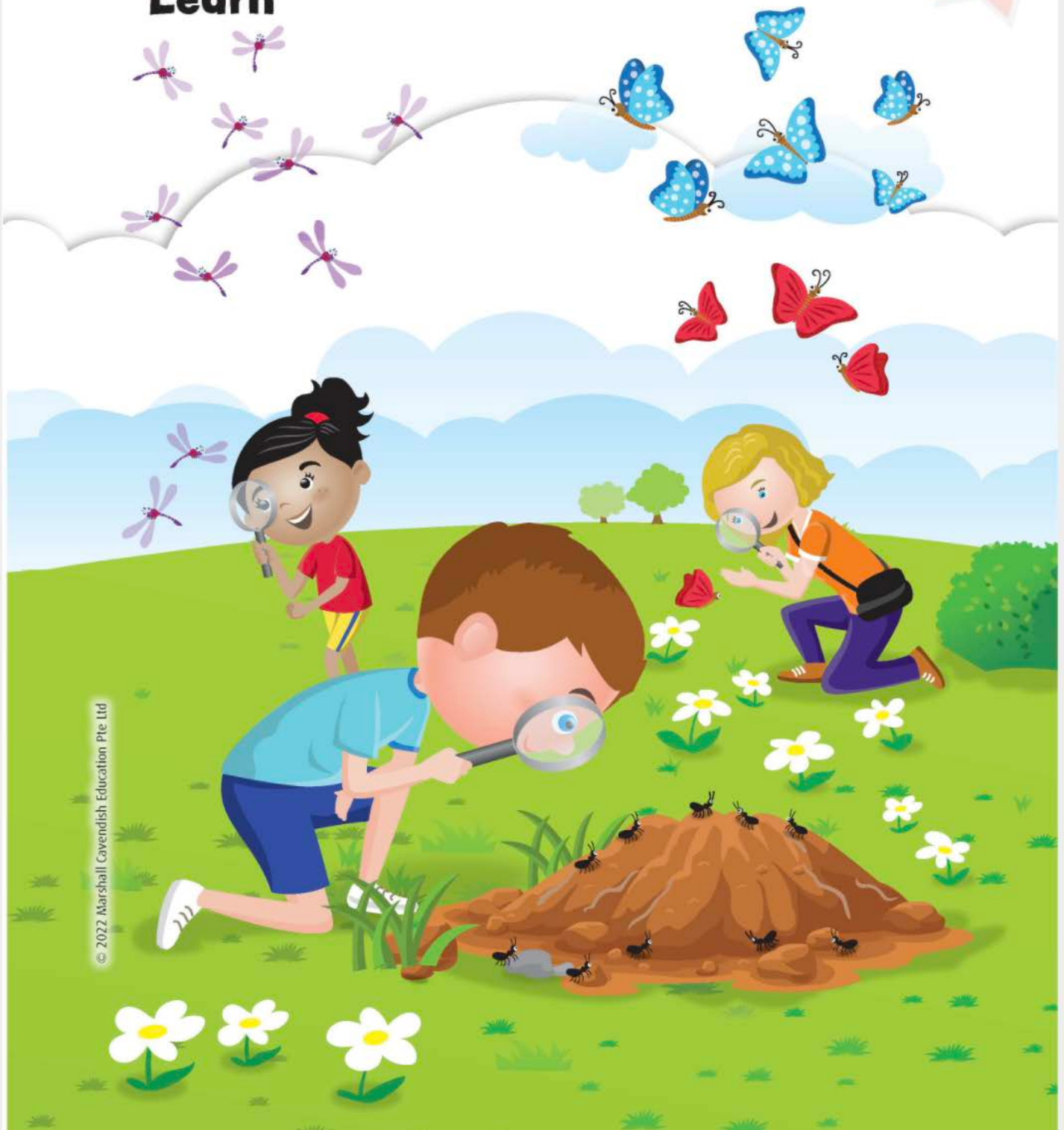

© 2022 Marshall Cavendish Education Pte Ltd

What numbers make 10?

Learn Together

1. Count and write.

(a)

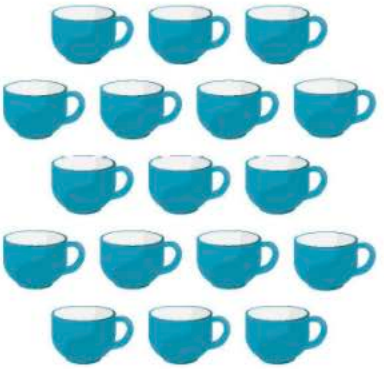

17

seventeen

(b)

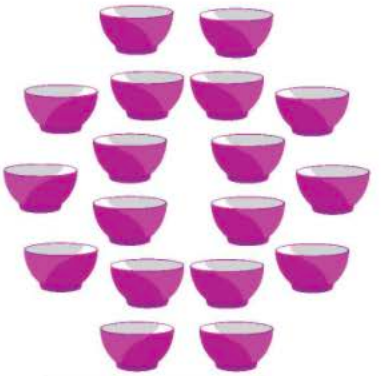

18

eighteen

(c)

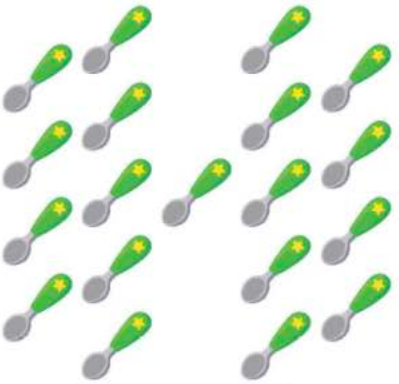

19

nineteen

(d)

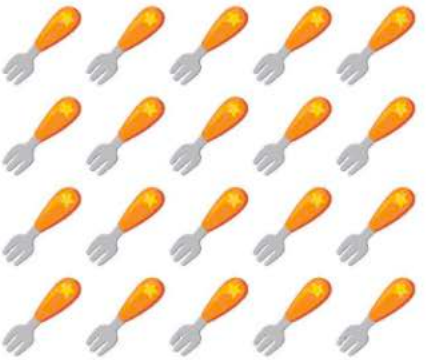

20

twenty

© 2022 Marshall Cavendish Education Pte Ltd

Name: _____ Date: _____

2. Count on from 10.
Write.

(a)

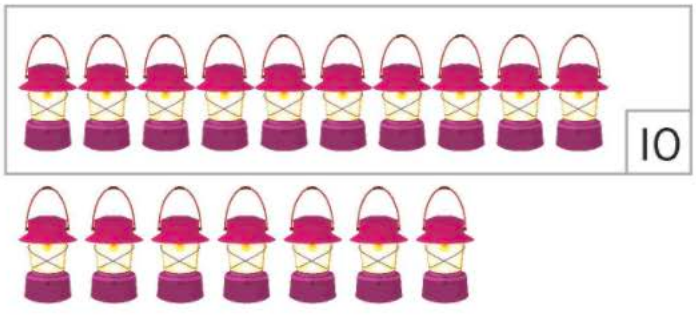

(b)

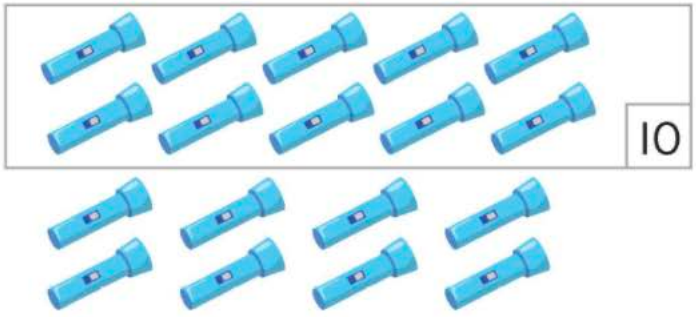

(c)

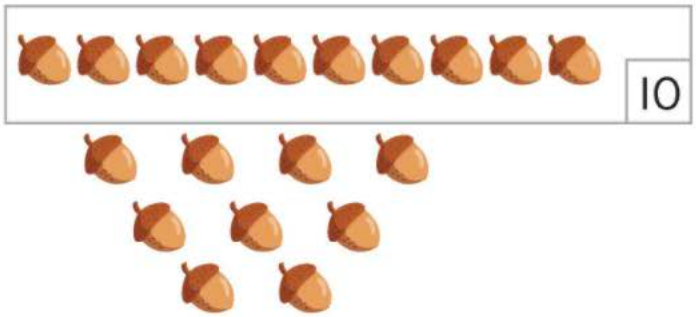

(d)

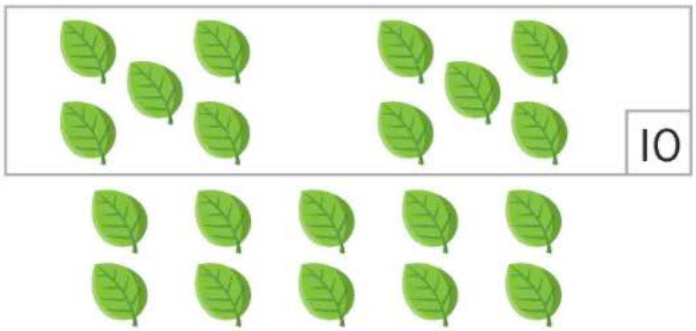

© 2022 Marshall Cavendish Education Pte Ltd

3. Circle to make 10.
Count on from 10.
Write.

(a)

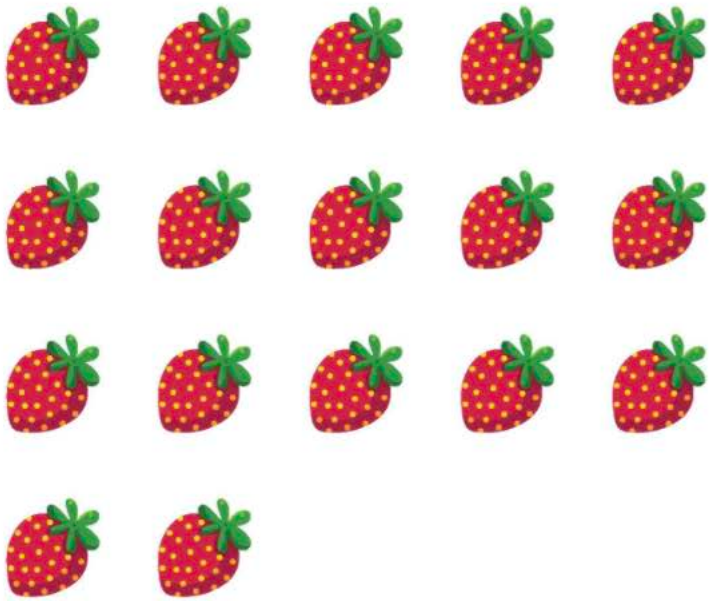

seventeen

(b)

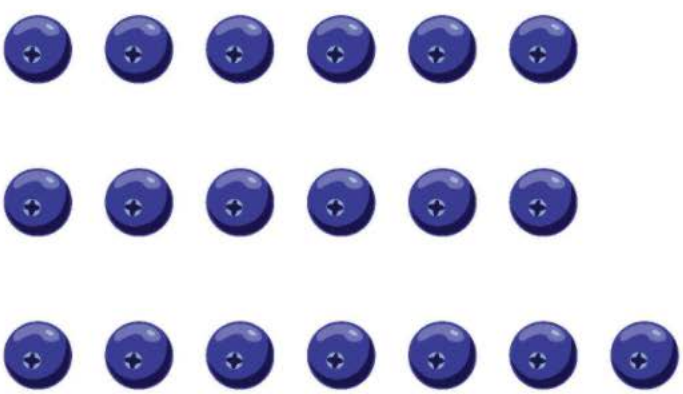

nineteen

© 2022 Marshall Cavendish Education Pte Ltd